Name _____ Date _____

Use RDW to solve the following problems.

1.

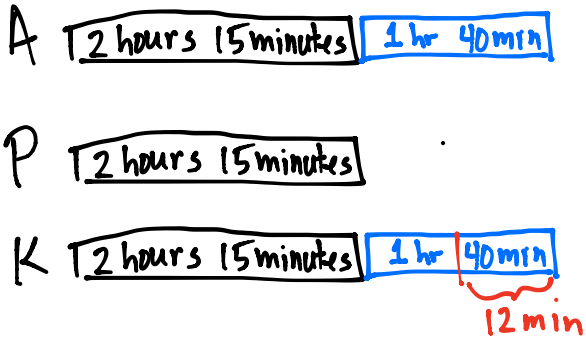

Ashley ran a marathon and finished 1 hour 40 minutes after P.J., who had a time of 2 hours 15 minutes. Kerry finished 12 minutes before Ashley. How long did it take Kerry to run the marathon?

Kerry

2hr 15 min + 1hr 40min − 12 min

3 min

= 3hr 43 min

Kerry took 3hr 43 min to run the marathon

2.

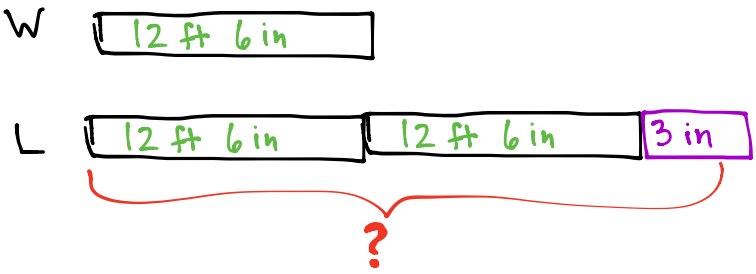

Mr. Foote's deck is 12 ft 6 in wide. Its length is twice the width plus 3 more inches. How long is the deck?

12 ft 6in + 12 ft 6in + 3in

24 ft 1 ft

= 25 ft 3 in

The deck is 25 ft 3 in long.

3. Mrs. Lorentz bought 12 pounds 8 ounces of sugar. This is $\frac{1}{4}$ of the sugar she will use to make sugar cookies in her bakery this week. If she uses 10 ounces of sugar for each batch of sugar cookies, how many batches of sugar cookies will she make in a week?

12 pounds 8 ounces = 200 ounces

She will make 20 batches of cookies.

$$\begin{array}{r} {}^{1}12 \\ \times 16 \\ \hline 72 \\ +\ 120 \\ \hline 192 \end{array}$$

$$\begin{array}{r} 20 \\ 10\overline{)200} \\ -20\downarrow \\ \hline 00 \end{array}$$

© 2014 Common Core, Inc. All rights reserved. commoncore.org

4. Beth Ann practiced piano for 1 hour 5 minutes each day for 1 week. She had 5 songs to practice and spent the same amount of time practicing each song. How long did she practice each song during the week?

1 hour 5 minutes = 65 minutes

65 minutes x 7 = 455 min in a week

$$\begin{array}{r} 91 \\ 5\overline{)455} \\ -45\downarrow \\ \hline 05 \\ -5 \\ \hline 0 \end{array}$$

She practiced each song for 91 minutes.

5. The concession stand has 18 gallons of punch. If there are a total of 240 students who want to purchase 1 cup of punch each, will there be enough punch for everyone?

1 gal = 4 qt = 8 pt = 16 cups

1 qt = 2 pt

1 pt = 2 cups

18 x 16 = 288 cups

Yes, there will be enough punch for everyone.

© 2014 Common Core, Inc. All rights reserved. commoncore.org