Name _____ Date _____

1. Complete the chart by answering true or false.

Attribute	Polygon	True or False
Example: **3 Sides**	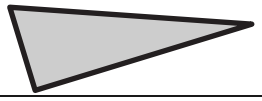	True
4 Sides	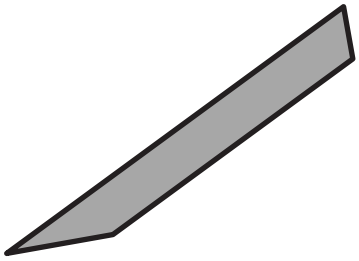	True
2 Sets of Parallel Sides	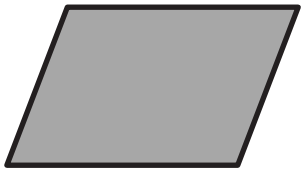	True
4 Right Angles	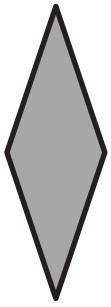	False
Quadrilateral	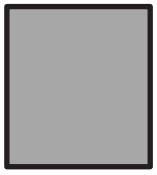	True

© 2014 Common Core, Inc. All rights reserved. commoncore.org

2. a.

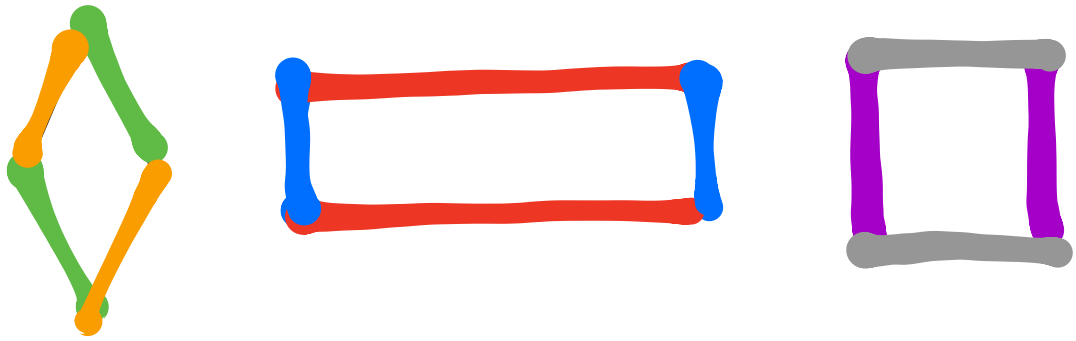

Each quadrilateral below has at least 1 set of parallel sides. Trace each set of parallel sides with a colored pencil.

b. Using a straightedge, sketch a different quadrilateral with at least 1 set of parallel sides.

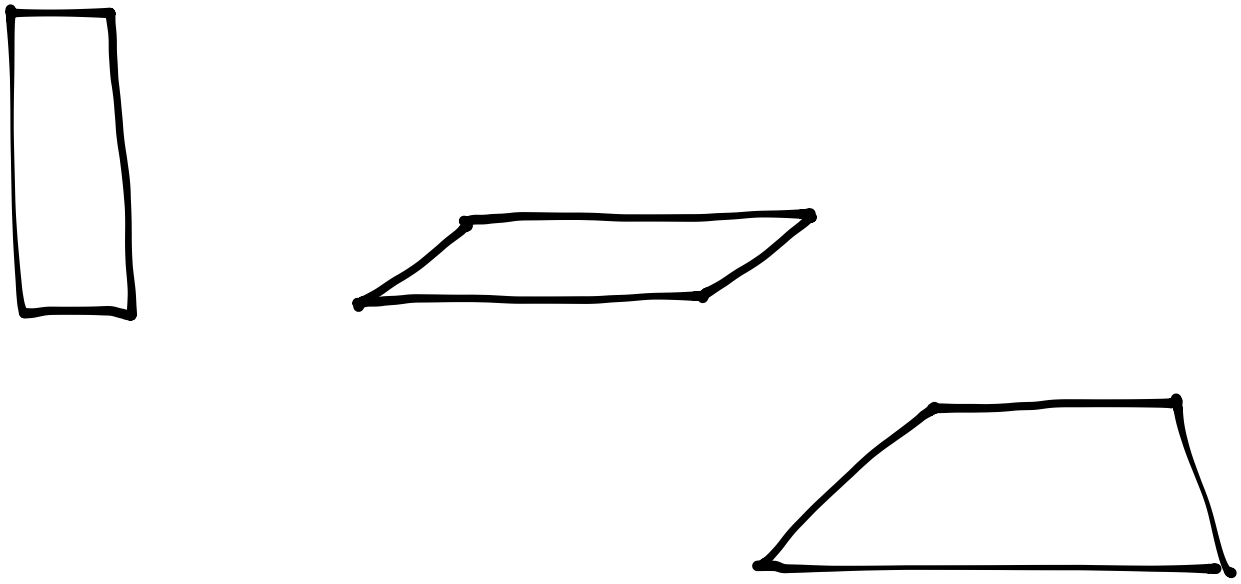

Answers will vary. Here are some examples.

© 2014 Common Core, Inc. All rights reserved. commoncore.org