Name _____ Date _____

1. Label the unknown side lengths of the regular shapes below. Then, find the perimeter of each shape.

a.

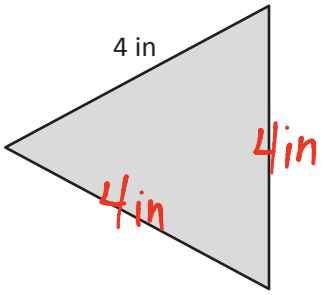

Perimeter = 12 in

b.

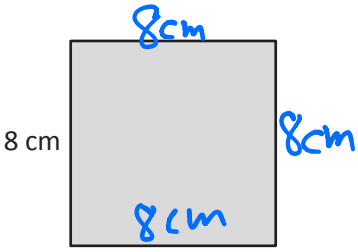

Perimeter = 32 cm

c.

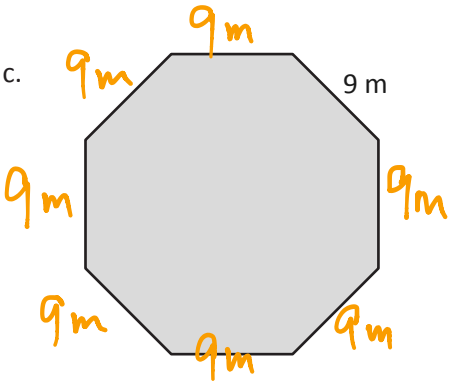

Perimeter = 72 m

d.

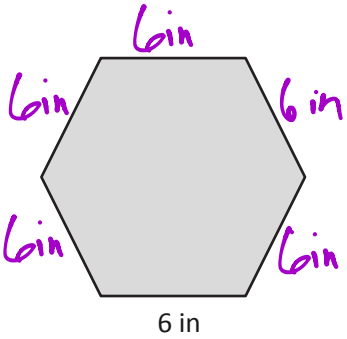

Perimeter = 36 in

2.

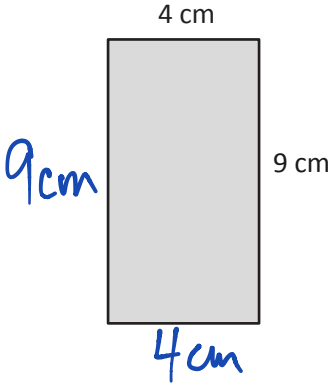

Label the unknown side lengths of the rectangle below. Then, find the perimeter of the rectangle.

Perimeter = 26 cm

© 2014 Common Core, Inc. All rights reserved. commoncore.org

3.

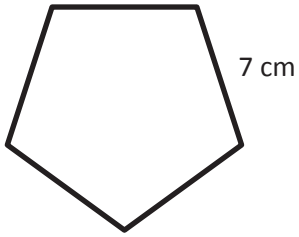

Roxanne draws a regular pentagon and labels a side length as shown below. Find the perimeter of Roxanne's pentagon.

P = 5 x 7cm

P = 35cm

4.

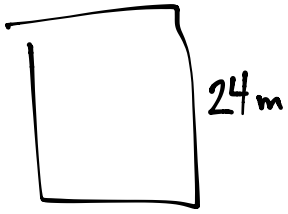

Each side of a square field measures 24 meters. What is the perimeter of the field?

P = 4 x 24m

P = 96 m

5.

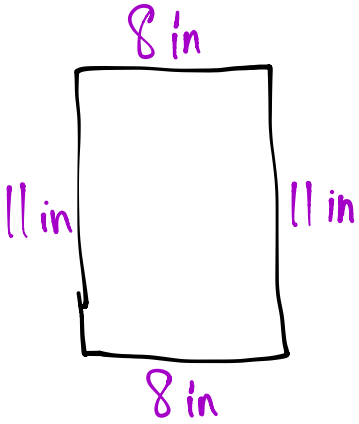

What is the perimeter of a rectangular sheet of paper that measures 8 inches by 11 inches?

P = 8 in + 11 in + 8 in + 11 in

P = 38 in

© 2014 Common Core, Inc. All rights reserved. commoncore.org